Calcul différentiel et intégral pour les sciences de la vie I
MAT1730
Test 1

Professeur: Benoit Dionne

Question 1

4 points Find the derivative of the following function : $f(x) = \dfrac{x^5 \ln(x)}{4x + 6e^x}$.

Solution:
We have $f(x) = g(x)/h(x)$, where $g(x) = x^5 \ln(x)$ and $h(x) = 4x + 6e^x$. Since

$$g'(x) = 5x^4 \ln(x) + x^5 \left(\frac{1}{x}\right) = 5x^4 \ln(x) + x^4 = x^4(5\ln(x) + 1) \ ,$$

we have

$$f'(x) = \frac{g'(x)h(x) - g(x)h'(x)}{h^2(x)} = \frac{x^4(5\ln(x) + 1)(4x + 6e^x) - x^5 \ln(x)(4 + 6e^x)}{(4x + 6e^x)^2}$$

Question 2

4 points Over the course of a year, the city of Ottawa has its highest average monthly temperature of $23°\mathrm{C}$ in August and its lowest monthly average of $-3°\mathrm{C}$ in February. Assume that temperature varies sinusoidally over a period of one year. Find the parameters in the standard cosine description , i.e.,

$$f(x) = M + A\cos\left(\frac{2\pi}{P}(t - T)\right) \ ,$$

where t is in months, and $t = 0$ correspond to the month of January. Draw the graph of the function and identify the four parameters A, B, Φ, T in the graph. Give the names of the four parameters.

Solution:

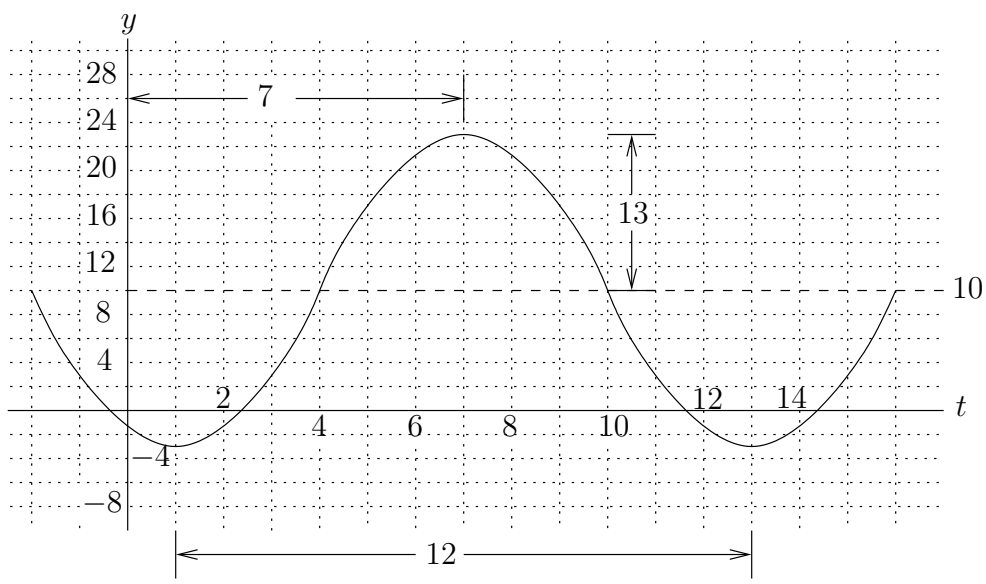

The mean is $M = \dfrac{23 - 3}{2} = 10$, the amplitude is $A = \dfrac{23 + 3}{2} = 13$, the period is 12 months and the phase is $T = 7$ months. We get the following graph.

$y = f(t)$

Question 3

4 points **a**) Find the following limit without using a calculator

$$\lim_{x \to -2} \frac{|x+3|-1}{x^2-4} \ .$$

b) Does the following limit exist ? If yes, give the limit, if not, justify your answer. If you need a calculator to work out the answer, give at least 4 values of x that you tried.

$$\lim_{x \to 2} \frac{|x+3|-1}{x^2-4} \ .$$

Solution:

For $x > -3$, $|x+3| = x+3$ and we have

$$\frac{|x+3|-1}{x^2-4} = \frac{x+3-1}{x^2-4} = \frac{x+2}{(x-2)(x+2)} = \frac{1}{x-2} \ .$$

Since $f(x) = 1/(x-2)$ is continuous at $x = -2$, we have

$$\lim_{x \to -2} \frac{|x+3|-1}{x^2-4} = \lim_{x \to -2} \frac{1}{x-2} = \frac{1}{-2-2} = -\frac{1}{4} \ .$$

b) As we saw in (**a**), for $x > -3$, $|x+3| = x+3$ and we have

$$\frac{|x+3|-1}{x^2-4} = \frac{x+3-1}{x^2-4} = \frac{x+2}{(x-2)(x+2)} = \frac{1}{x-2} \ .$$

However,

n	$2-\frac{1}{n}$	$\frac{\lvert x+3\rvert-1}{x^2-4}=\frac{1}{x-2}$
1	1	-1
2	1.5	-2
3	5/3	-3
$\vdots$	$\vdots$	$\vdots$
n	$2-\frac{1}{n}$	$-n$
$\downarrow$	$\downarrow$	$\downarrow$
∞	2	$-\infty$

and

n	$2+\frac{1}{n}$	$\frac{\lvert x+3\rvert-1}{x^2-4}=\frac{1}{x-2}$
1	3	1
2	2.5	2
3	7/3	3
$\vdots$	$\vdots$	$\vdots$
n	$2+\frac{1}{n}$	n
$\downarrow$	$\downarrow$	$\downarrow$
∞	2	∞

We conjecture that $\lim_{x\to 2^+}\frac{|x+3|-1}{x^2-4}=\infty$ and $\lim_{x\to 2^-}\frac{|x+3|-1}{x^2-4}=-\infty$. Since

$$\lim_{x\to 2^+}\frac{|x+3|-1}{x^2-4}\neq\lim_{x\to 2^+}\frac{|x+3|-1}{x^2-4}\ ,$$

the limit doesn't exist.

Question 4

4 points Use the definition of the derivative to calculate the derivative of the function $f(x)=(18x-11)^2+2009$

$$\begin{aligned}
f'(x)&=\lim_{h\to 0}\frac{f(x+h)+-f(x)}{h}=\lim_{h\to 0}\frac{\big((18(x+h)-11)^2+2009\big)-\big((18x-11)^2+2009\big)}{h}\\
&=\lim_{h\to 0}\frac{(18x+18h-11)^2-(18x-11)^2}{h}\\
&=\lim_{h\to 0}\frac{(18x-11)^2+36h(18x-11)+(18h)^2-(18x-11)^2}{h}\\
&=\lim_{h\to 0}\frac{36h(18x-11)+(18h)^2}{h}=\lim_{h\to 0}\big(36(18x-11)+18^2h\big)=36(18x-11)
\end{aligned}$$

Question 5

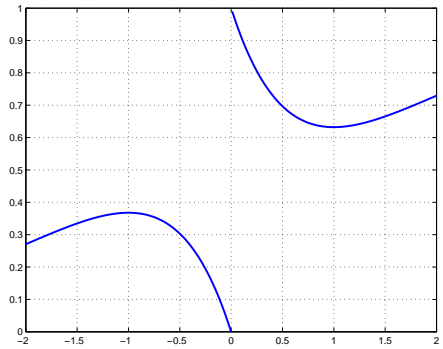

4 points Consider the graph of a function f below.

Find the critical points of f. Determine the intervals where f' is positive and the intervals where f' is negative.

Solution:
We have three critical points : at $x = -1$ and $x = 1$, where the derivative is null, and at $x = 0$, where the derivative doesn't exist.

The function is decreasing for $-2 \leq x < -1$ and $0 < x < 1$, and the fonctions is increasing for $-1 < x < 0$ and $1 < x \leq 2$.

Question 6

8 points The human metabolism will break down morphine in the blood stream to 60% of its original amount within a 4-hour period. A patient is given a dose of 8 mg of morphine every 4 hours. The DTDS for the amount of morphine in the patient's body is given by

$$M_{n+1} = 0.6M_t + d = 0.6M_n + 8 \quad , \quad n = 0, 1, 2, \ldots$$

where t is measured in 4-hour intervals and morphine is measured just after a new dose has been administered.

a) What is the updating function of the DTDS ?

b) Find the fixed point of the DTDS if there is one.

c) Find the general solution formula for the DTDS, i.e., $M_t = ...$

d) Graph the updating function and draw the cobwebbing, starting from $M_0 = 5$ for at least 4 steps.

e) Is the fixed point stable or unstable ?

f) The doctor wants to adjust the dose d so that the patient has 30 mg of morphine in the blood stream in the long run. What should the dose d be in that case ?

Solution:
a) The generatrice function is $f(x) = 0.6x + 8$.

b) p is an steady state if $f(p) = p$. Thus,

$$f(p) = p \Rightarrow p = 0.6p + 8 \Rightarrow 0.4p = 8 \Rightarrow p = 20 \ .$$

c) The general solution is

$$M_n = 0.6^n(M_0 - p) + p = 0.6^n(M_0 - 20) + 20 \quad , \quad n = 0, 1, 2, \ldots$$

Another form for the solution is

$$M_n = 0.6^n M_0 + 8(1 + 0.6 + 0.6^2 + 0.6^3 + ... + 0.6^{n-1}) \quad , \quad n = 1, 2, \ldots$$

d)

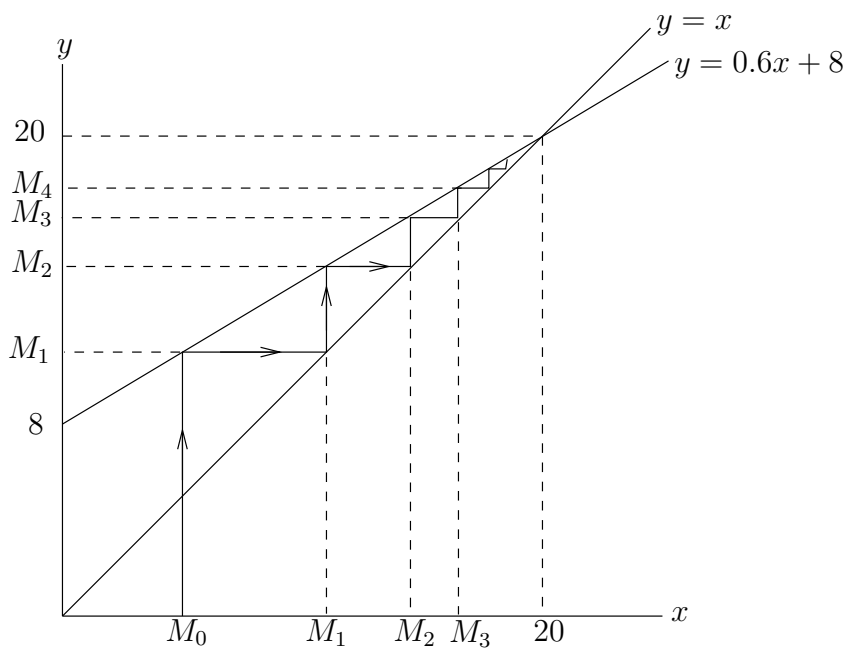

e) Since we have a linear system of the form $M_{n+1} = rM_n + b$ with $|r| < 1$, the equilibrium is stable. The stability is also obvious from cobwebbing as done in (**d**).

f) If we want the patient to have 30 mg of morphine in the blood in the long run, we must have an equilibrium point p such that $0.6p > 30$; namely, $p > 50$. We have $M_{n+1} = 0.6M_n + b$. The equilibrium point p is given by $p = 0.6p + b$. Thus, $p = 5b/2$. We need to choose $p = 5b/2 > 50$; namely, $b > 20$ mg per four hours.

We need to choose a dose b larger than 20 mg per four hours.